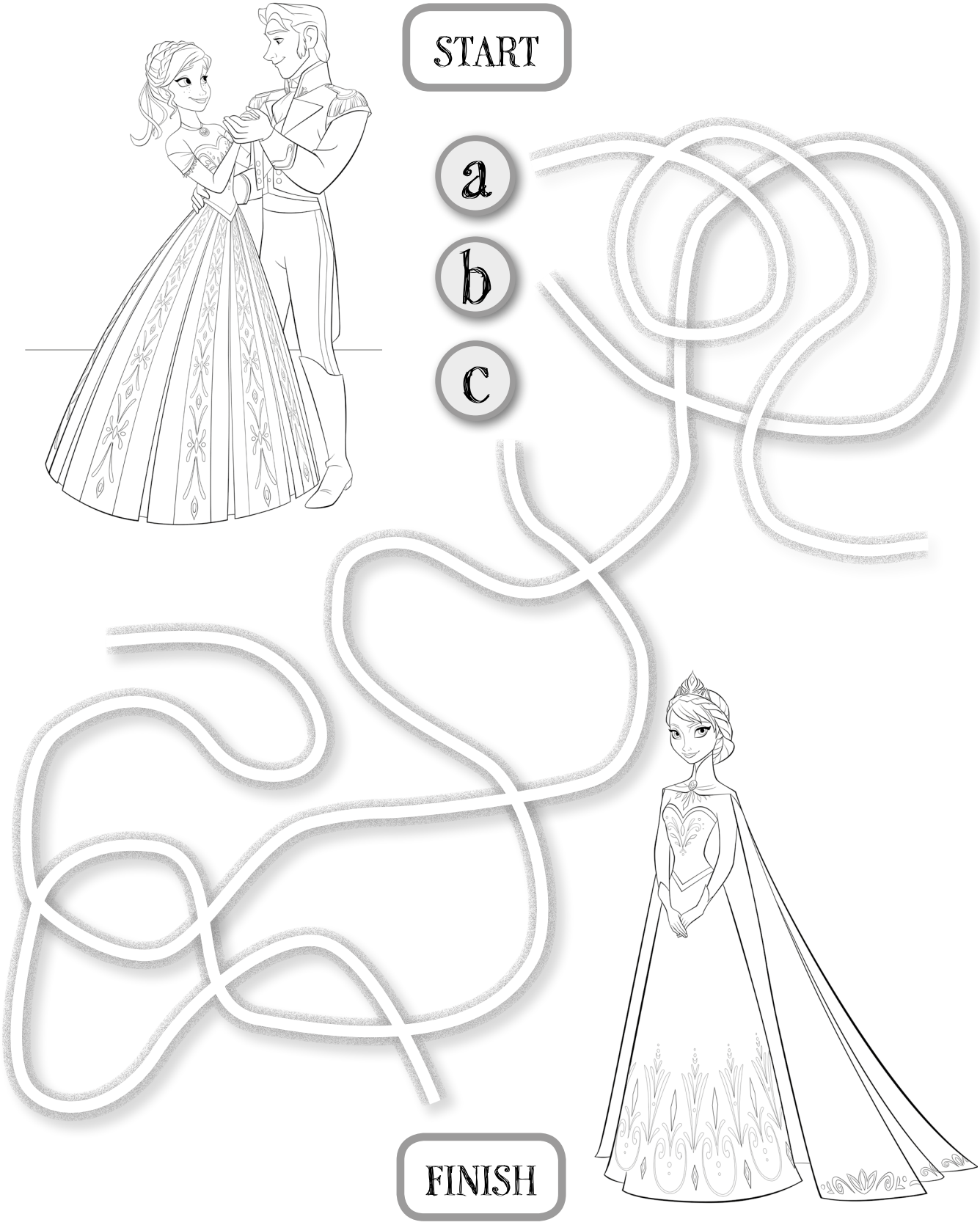

Can you work out which of the three paths will lead Princess Anna and Hans to Queen Elsa?